MATHEMATICS

KEY STAGE 2 2005

TEST B

LEVELS 3–5

CALCULATOR ALLOWED

PAGE	MARKS
5	
7	
9	
11	
13	
15	
17	
19	
21	
TOTAL	

BORDERLINE CHECK	

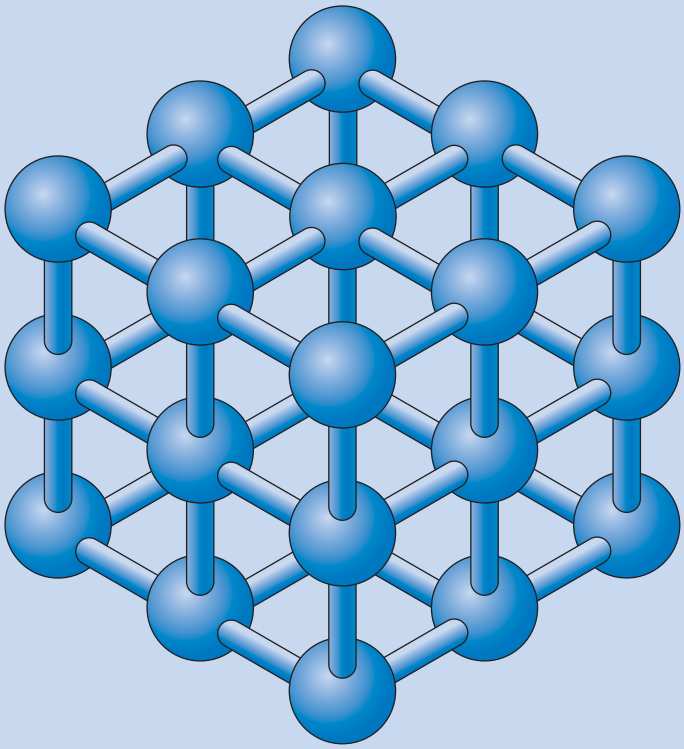

First Name

Last Name

School

Sourced from SATs-Papers.co.uk https://www.SATs-Papers.co.uk

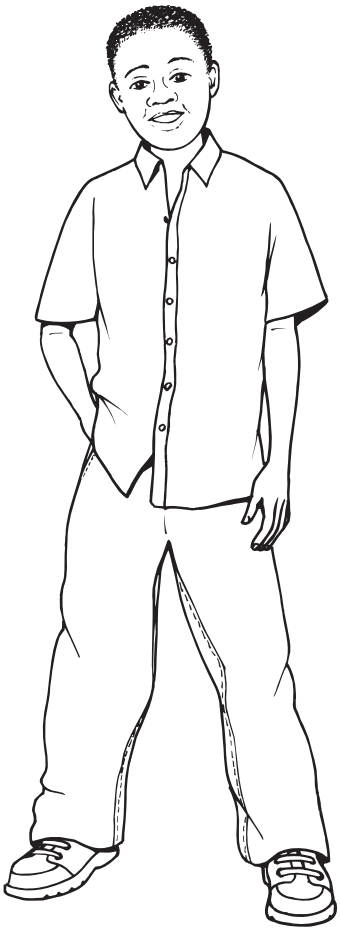

Josh

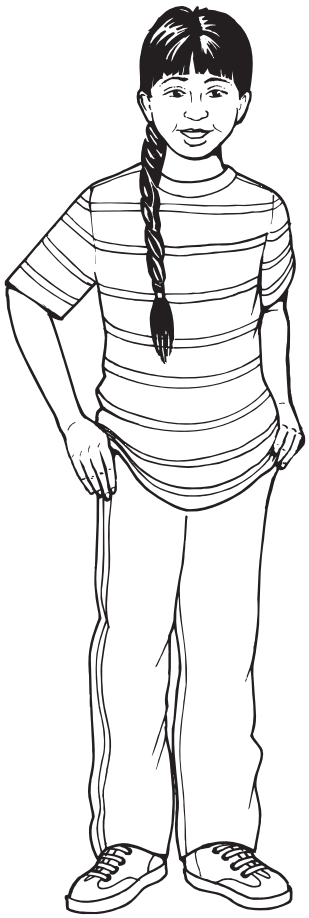

Sapna

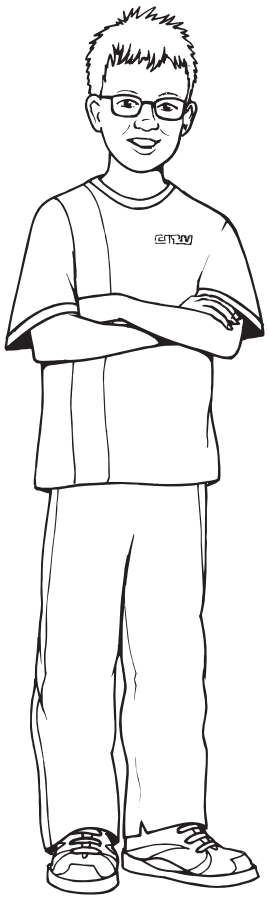

Robbie

Instructions

You **may** use a calculator to answer any questions in this test.

Work as quickly and as carefully as you can.

You have **45 minutes** for this test.

If you cannot do one of the questions, **go on to the next one**.
You can come back to it later, if you have time.

If you finish before the end, **go back and check your work**.

Follow the instructions for each question carefully.

This shows where you need to put the answer.

If you need to do working out, you can use any space on a page.

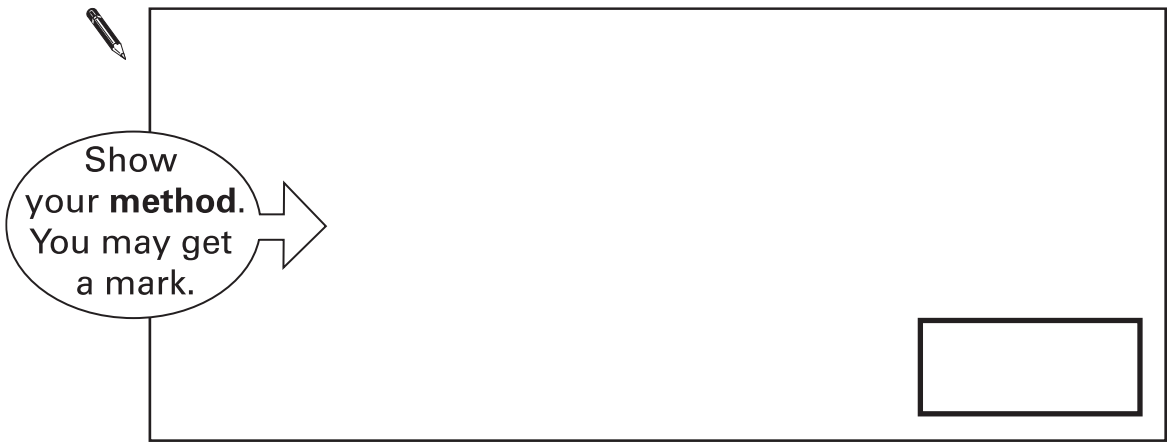

Some questions have an answer box like this:

For these questions you may get a mark for showing your method.

1 Write these prices in order from smallest to largest.

99p £10.50

£0.75 £9 £2.05

smallest largest

1 mark

2 Circle the numbers that add up to 100

64 32 16 8 4 2 1

1 mark

3 Here is a shape.

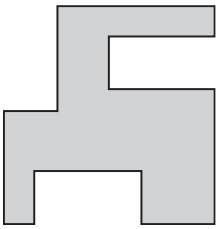

Put a tick (✓) on the shape below which is the same as the one above.

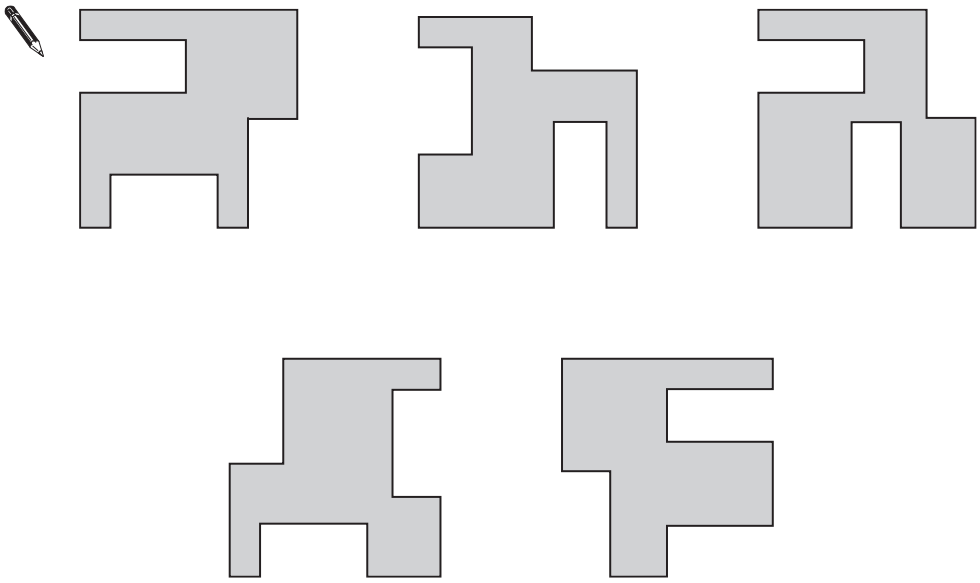

3

1 mark

Total out of 3

4

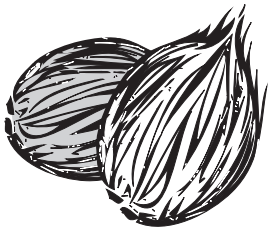

These are the prices of coconuts and bananas.

coconuts
78p each

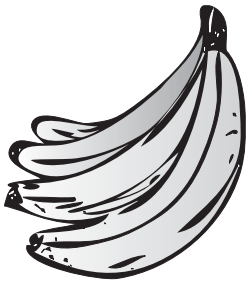

bananas
£1.20 for 1kg

Josh buys **one coconut** and **half a kilogram** of **bananas**.

How much does he spend altogether?

Show your **method**. You may get a mark.

£

4ai

4aii

2 marks

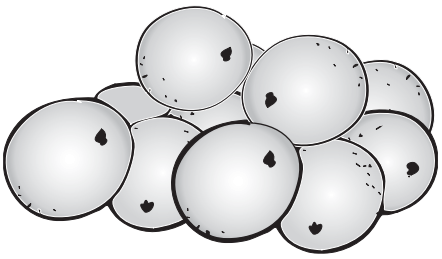

Oranges cost **25p** each.

How many oranges can Josh buy for **£1.50**?

4b

1 mark

5

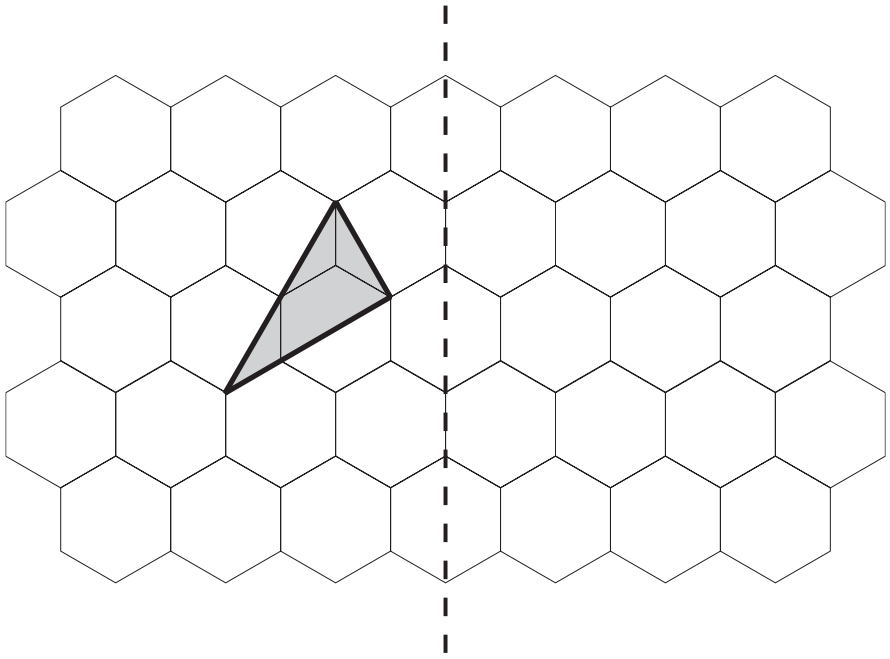

This grid is made of hexagons.

Draw the reflection of the shaded shape on the grid.

5

1 mark

6 Each missing digit in these calculations is **2**, **5** or **7**

Write in the missing digits.

You may use each digit more than once.

$$\square + 1\,8 = \square\,\square$$

6a

1 mark

$$\square\,\square \times 3 = \square\,\square$$

6b

1 mark

Total out of 6

7 This table shows information about four solid shapes.

Complete the table.

One has been done for you.

	number of **flat** surfaces	number of **curved** surfaces
sphere	0	1
cone		
cuboid		
cylinder		

7i

7ii

2 marks

8 A shop sells different kinds of greeting cards.

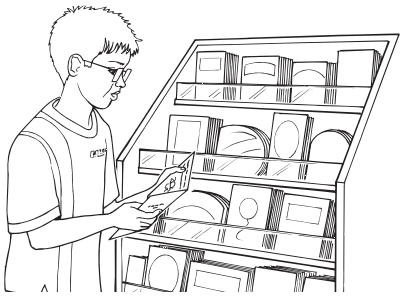

This pictogram shows how many they sold in a week.

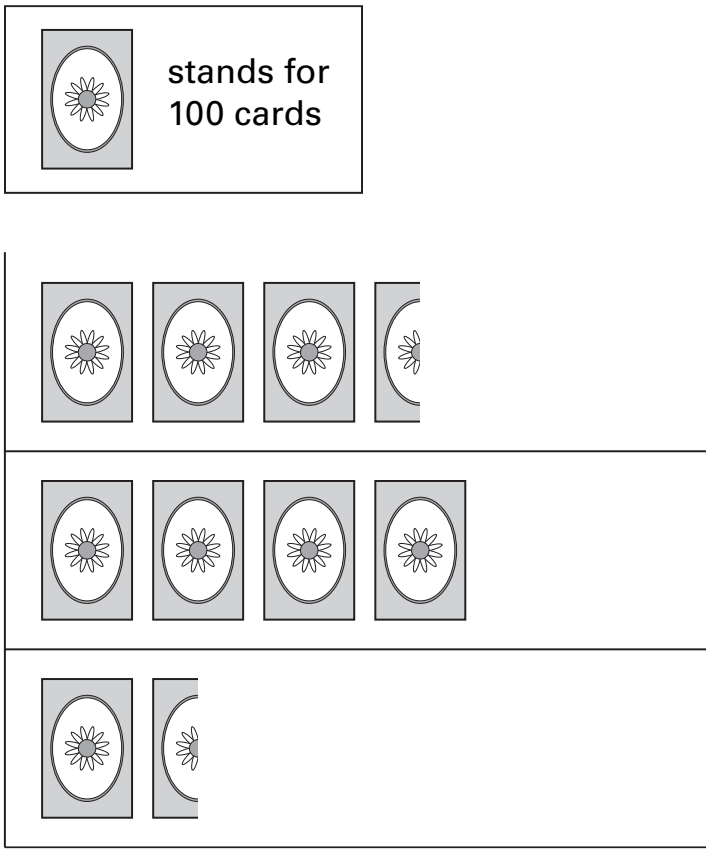

Estimate how many Birthday cards were sold.

8a

1 mark

Estimate how many more Thank You cards than Get Well cards were sold.

8b

1 mark

Total out of 4

9

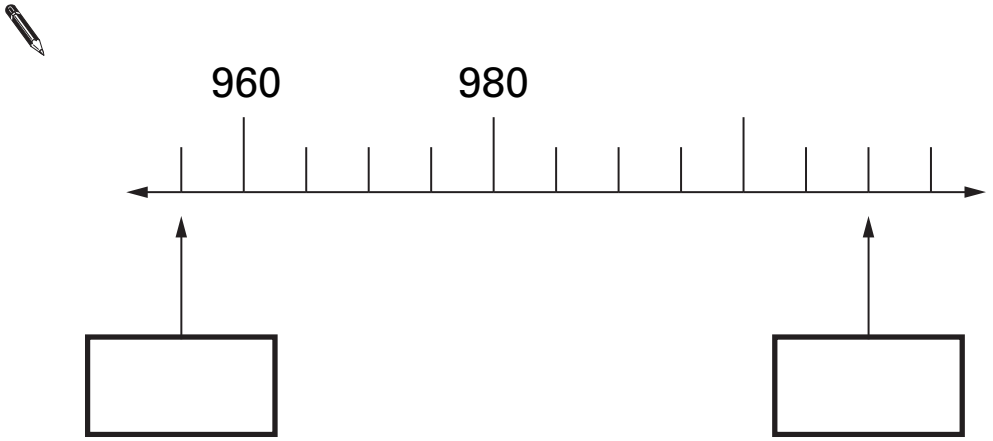

Here is part of a number line.

Write the two missing numbers in the boxes.

9a

1 mark

9b

1 mark

10

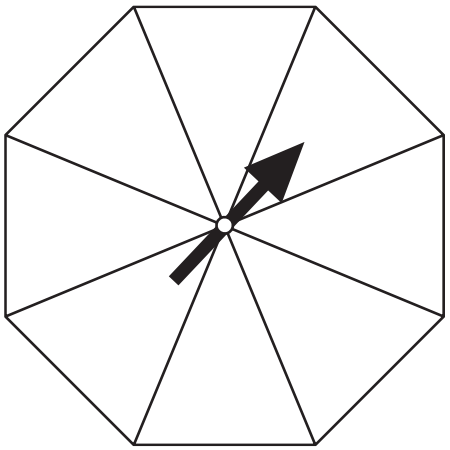

Here is a spinner which is a regular octagon.

Write 1, 2 or 3 in each section of the spinner so that
1 and 2 are equally likely to come up and
3 is the least likely to come up.

10i

10ii

2 marks

11

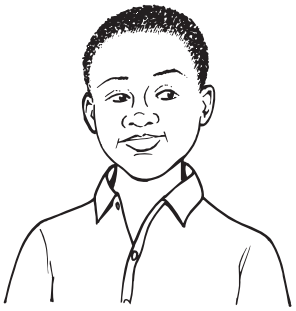

Josh thinks of a number.

He adds 4

He multiplies his result by 3

Then he takes away 9

His final answer is 90

What number did Josh start with?

11

1 mark

12

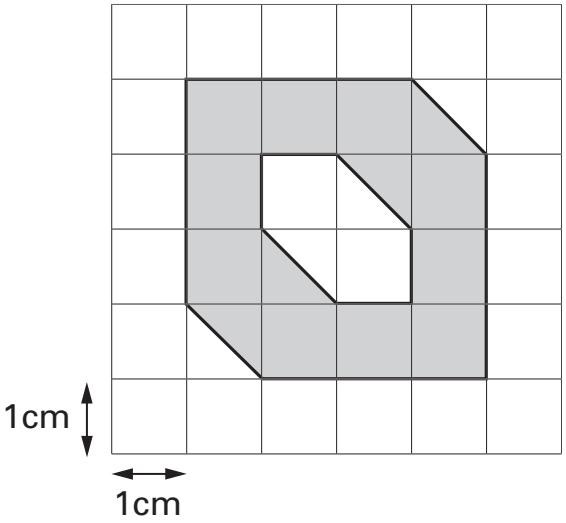

Here is a 1cm square grid.

Some of the grid is shaded.

What is the **area** that is shaded?

cm^2

12

1 mark

Total out of 6

13

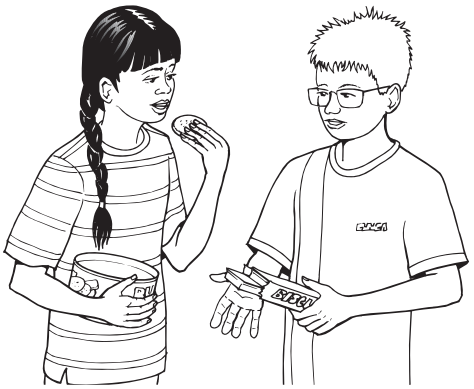

Sapna and Robbie have some biscuits.

Altogether they have **14** biscuits.

Sapna has **2 more** biscuits than Robbie.

How many biscuits do Sapna and Robbie each have?

Sapna ☐ **Robbie** ☐

13

1 mark

14

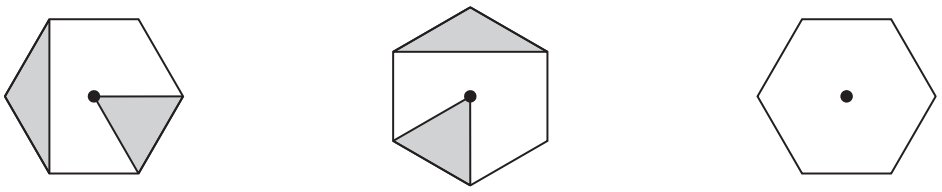

This pattern is made by turning a shape clockwise through 90° each time.

Draw the two missing triangles on the last shape.

14

1 mark

15

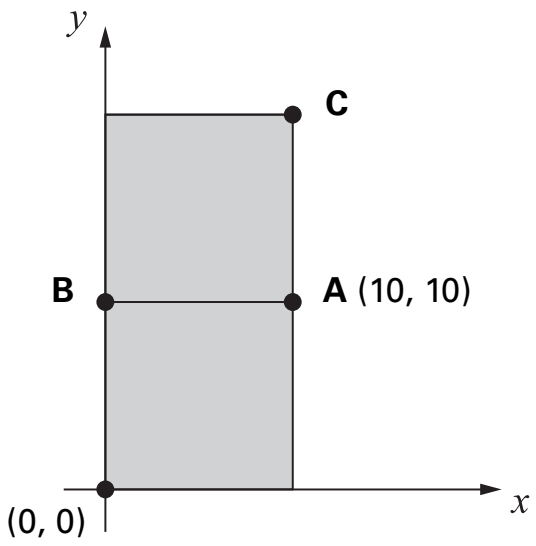

The diagram shows two identical squares.

A is the point (10, 10)

What are the coordinates of **B** and **C**?

B is (,)

15a

1 mark

C is (,)

15b

1 mark

Total out of 4

16 Write all the factors of 30 which are **also** factors of 20

16i

16ii

2 marks

. . . . . .

17 17 multiplied by itself gives a **3-digit** answer.

1	7	×	1	7	=	2	8	9	

What is the **smallest** 2-digit number that can be multiplied by itself to give a **4-digit** answer?

		×			=				

17

1 mark

18

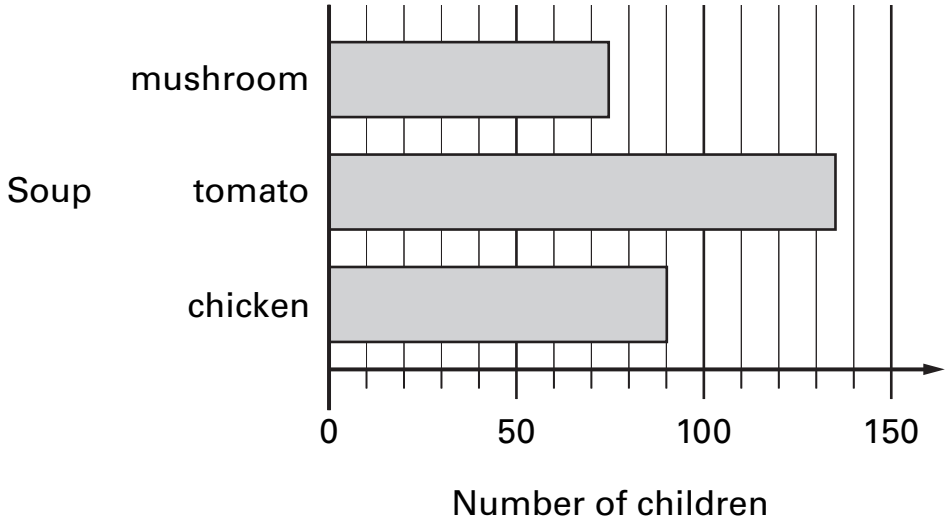

All the children at Park School chose their favourite soup.

The graph shows the results.

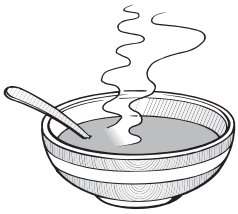

How many **more** children chose **chicken** soup than **mushroom** soup?

18a

1 mark

Robbie says,

'More than half of the children chose tomato soup'.

Is he correct?
Circle Yes or No.

Yes / No

Explain how you can tell from the graph.

.....

.....

.....

18b

1 mark

Total out of 5

19

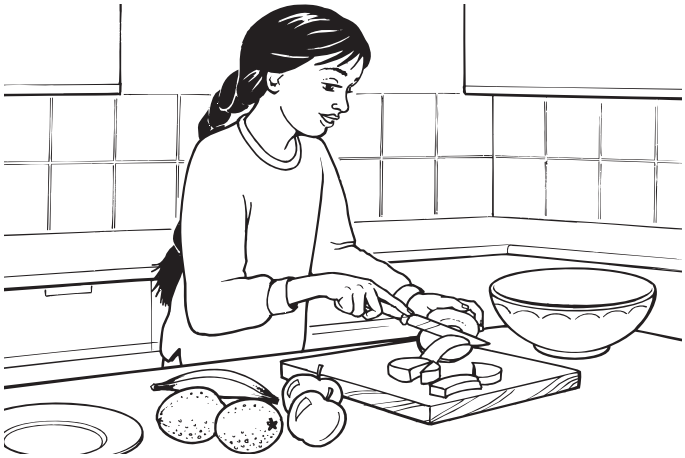

Sapna makes a fruit salad using bananas, oranges and apples.

For every one banana, she uses 2 oranges and 3 apples.

Sapna uses 24 fruits.

How many **oranges** does she use?

Show your **method**. You may get a mark.

oranges

19i

19ii

2 marks

20 7.4 8.1 9.4 10

Which two of these numbers, when multiplied together, have the answer closest to 70?

☐ and ☐

20

1 mark

21

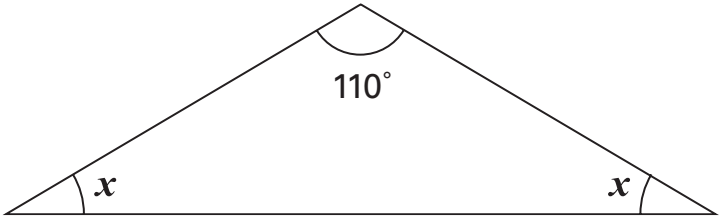

Here is an isosceles triangle.

Not to scale

Calculate the size of angle x.

Do **not** use a protractor (angle measurer).

$x =$ ☐ °

21

1 mark

Total out of 4

22

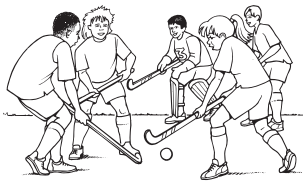

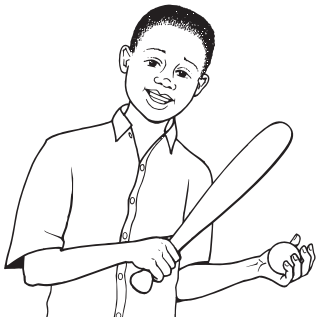

On Monday all the children at Grange School each play one sport.

They choose either hockey or rounders.

There are **103** children altogether in the school.

27 girls choose hockey.

Write all this information in the table.
Then complete the table.

	hockey	rounders	Total
boys	22		
girls			53
Total			

22i

22ii

2 marks

23 Write in the missing numbers.

30% of 60 is ☐

30% of ☐ is 60

23a

1 mark

23b

1 mark

24

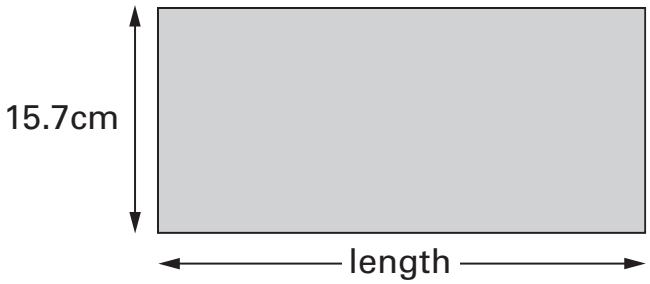

Here is a rectangle with a width of 15.7 centimetres.

Not actual size

The **perimeter** of this rectangle is 85 centimetres.

Calculate the length of the rectangle.

Show your **method**. You may get a mark.

☐ **cm**

24i

24ii

2 marks

Total out of 6

25

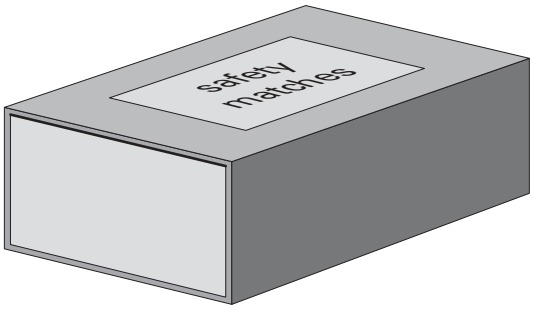

A box contains 220 matches and weighs 45 grams.

The empty box weighs 12 grams.

Calculate the weight of **one** match.

Show your **method**. You may get a mark.

g

25i

25ii

2 marks

End of test

Total out of 2

Sourced from SATs-Papers.co.uk https://www.SATs-Papers.co.uk

Sourced from SATs-Papers.co.uk https://www.SATs-Papers.co.uk

© Qualifications and Curriculum Authority 2005

QCA key stage 2 team, 83 Piccadilly, London W1J 8QA

Order refs:
QCA/05/1365 (pupil pack)
QCA/05/1360 (mark schemes pack)

Sourced from SATs-Papers.co.uk https://www.SATs-Papers.co.uk